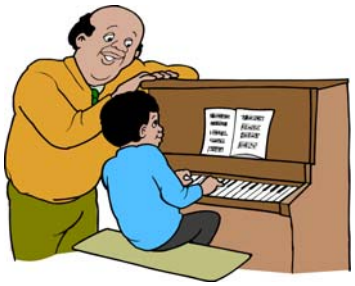

Pentatonic Practice

Name _____

Class _____

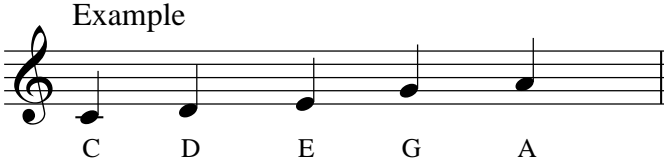

Example

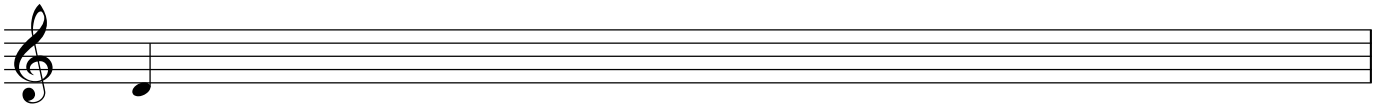

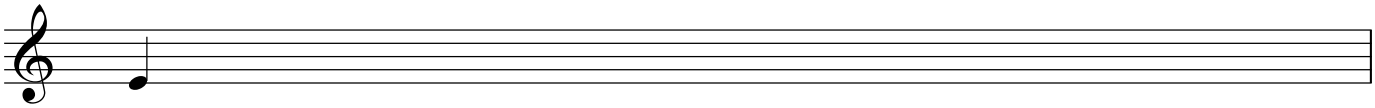

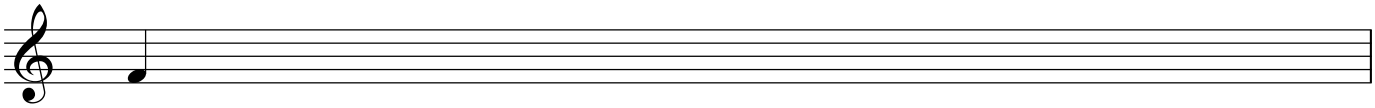

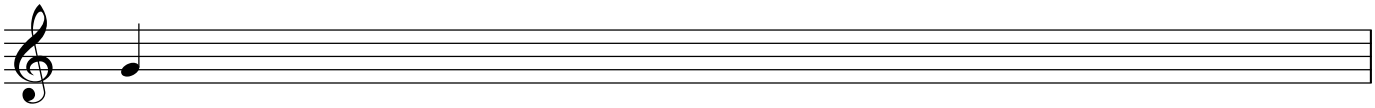

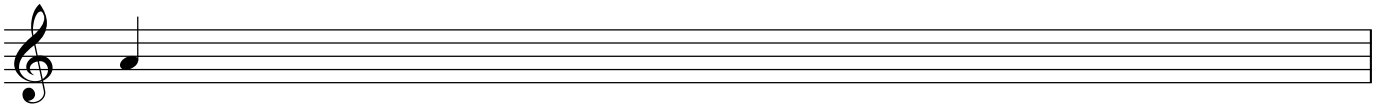

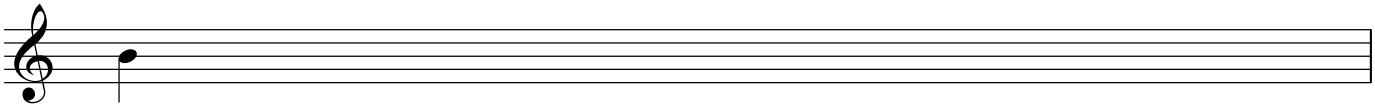

Write the notes on the staves below to the Major Pentatonic Scales listed. The example shows the notes of the 1st, 2nd, 3rd, 5th, and 6th degrees of the scale.

© www.musictechteacher.com